DR. VIRENDRA SWARUP PUBLIC SCHOOL, KALYANPUR

SESSION: 2021-22

CLASS II

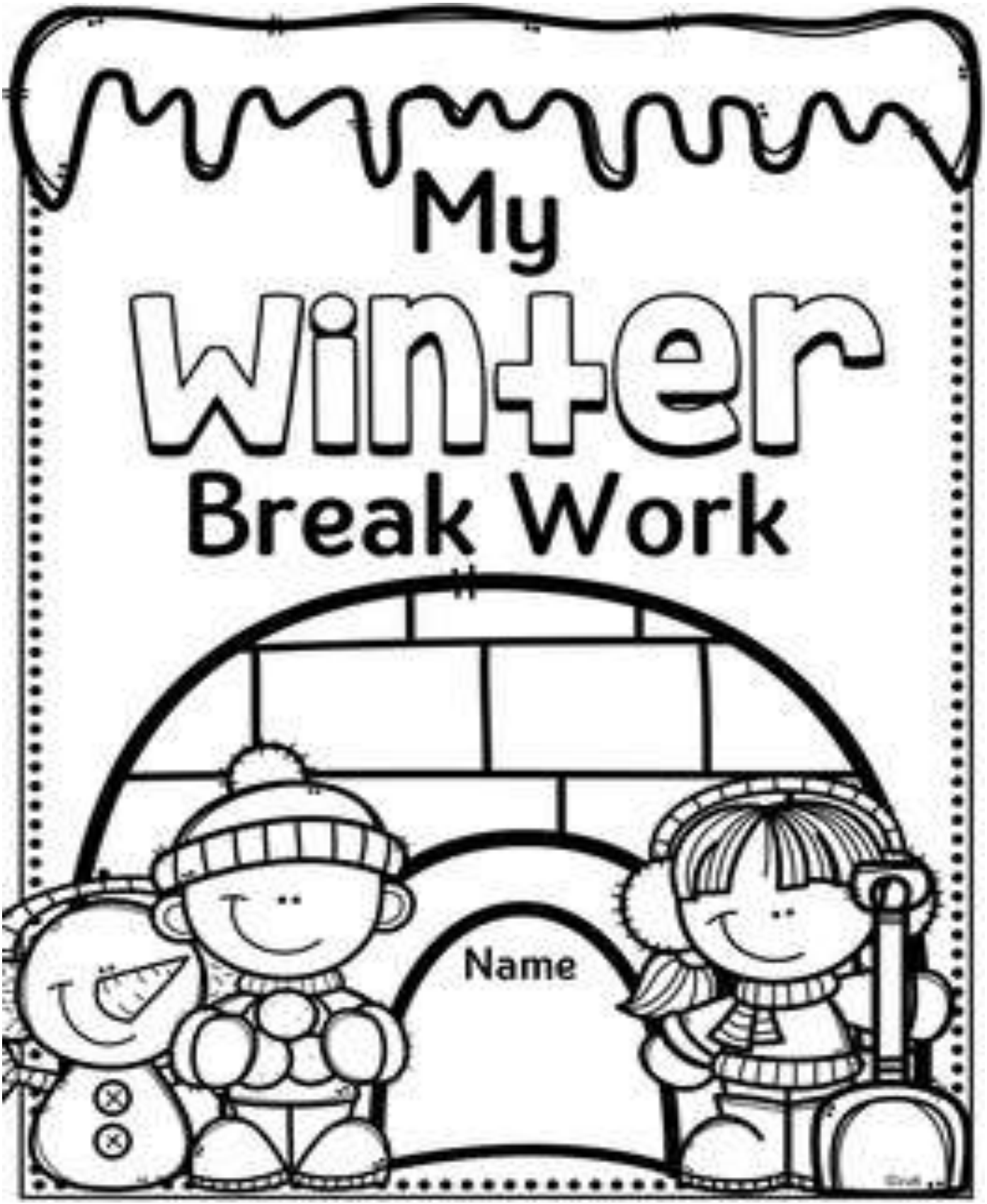

POINTS TO PONDER –

• The Holiday Homework in all subjects will be marked out of 10. No marks will be given in case the holiday homework is not submitted.
• All the sheets should be well labelled.
• The work should be neatly done under the supervision of parents.
• The work in different subjects should be handed over to the respective subject teacher latest by 25th January, 2022.

TAKE TIME OUT –

• Help your elders in small household chores.
• Try to stick to your usual regime.
• Practise speaking simple sentences in English.
• Search for 10 new vocabulary words and write it down in your vocabulary notebook.

MOST IMPORTANTLY – ENJOY THE HOLIDAYS!

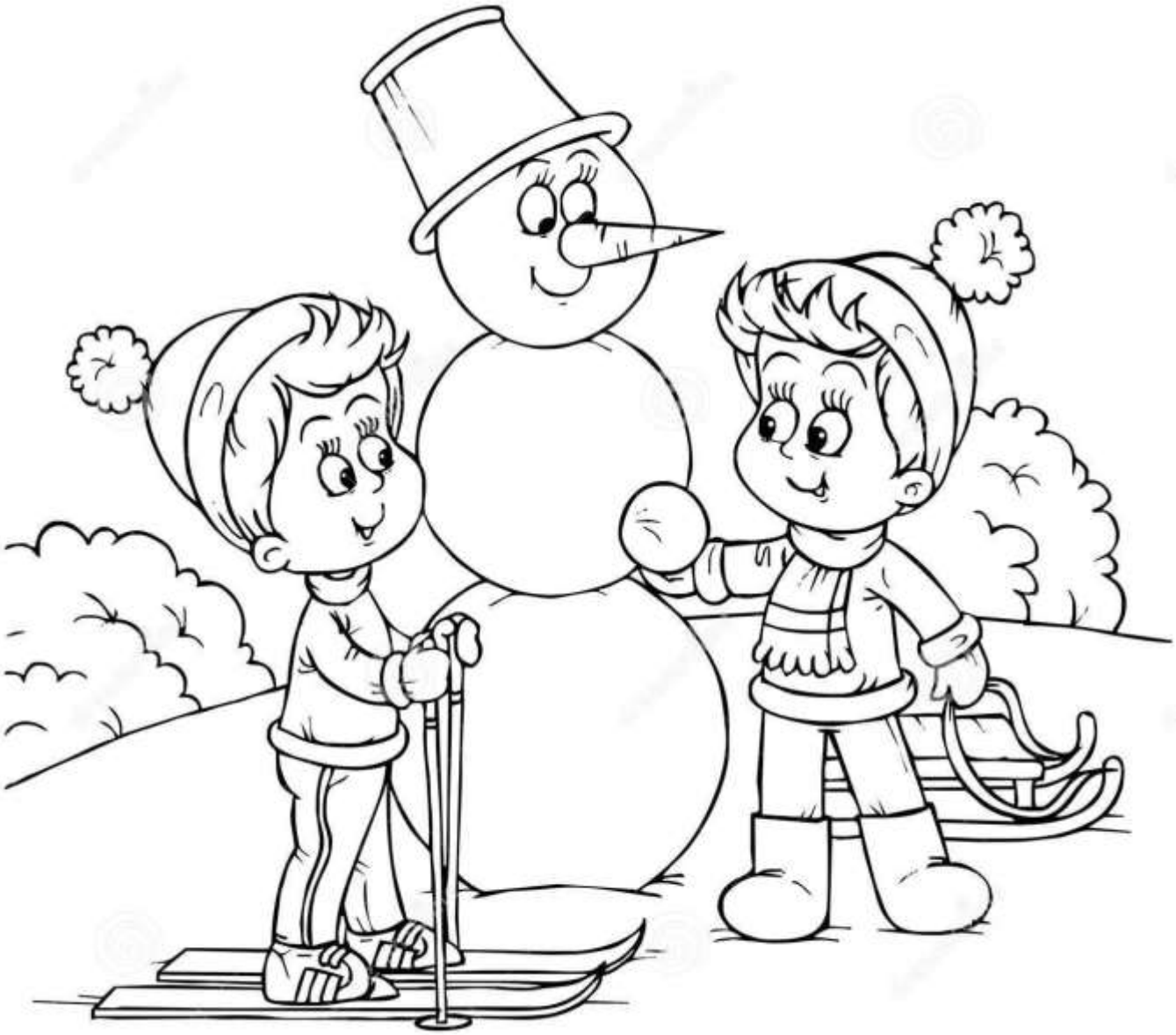

Winter Holiday Home Work

English

1. Read the Chapters:

a. A Christmas Song
b. Shopping Fun

2. Learn Poem : The Fly

Mathematics

1. Revise the tables 12 to 20

EVS

1. Revise Chapters:

a. Pollution
b. How we travel
c. Seasons

Hindi

1. **Learn Ques./Ans & book exercise: खट्टे अंगूर**
   नीम का पेड़
   विशेषण
2. **Learn Poem : खट्टे अंगूर**

Computer

Revise all the work done in notebook and book.

Art and Craft

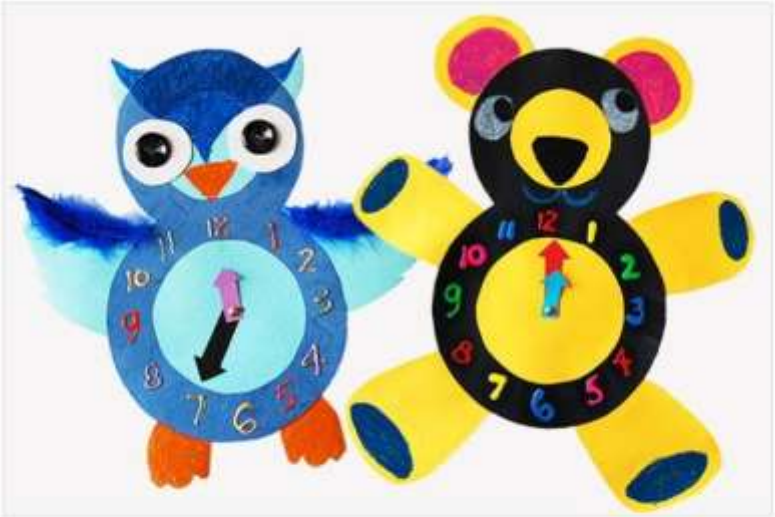

Make a 3D Animal Paper Clock

(Use glitter sheets, cardboard sheets, colourful sheets, feathers, old CDs and other decorative material required as per your choice)

Animal Paper Clocks

ART INTEGRATED LEARNING PROJECT WORK –

1. Subjects Integrated- Art, G.K., English

2. Nature of the activity - Individual

3. Type of activity - Visual

4. Procedure – Make a collage based on the **unique culture, delicious cuisines, wild life, different landscapes, tribes** etc related to Meghalaya.
Prepare a table mat [size- 15 inch length - 10 inch width] using this collage. Write 15 points related to Meghalaya on the reverse side of the mat prepared, mention your name and class and laminate it.
Material Required- Card board, colourful sheets, pictures of the heads mentioned above related to the Meghalaya state and any other decorative material as per your creative idea.

5. Date of submission 25th January 2022

NOTE- Get the print out of all the worksheets given and complete them.

DR. VIRENDRA SWARUP PUBLIC SCHOOL, KALYANPUR
WORKSHEET-1 [2021-22]

Name: _____ **Class II** **Date: _____**
Subject: English

Q.1 Fill in the blanks with the correct possessive form of the words given in the brackets:-

1. The _____ bag is full of letters. (postman)
2. Look at the _____ smiling face. (baby)
3. _____ toys are on the shelf. (Mala)
4. The _____ears are very big. (elephant)
5. _____ socks are full of gifts for children. (Santa)

Q.2 Read the sentences and write the describing words and the naming words.

	DESCRIBING WORDS	NAMING WORDS
1. Birbal was wise.	_____	_____
2. The apples are juicy.	_____	_____
3. It was a dark night.	_____	_____
4. The milk is hot.	_____	_____
5. Ravi gave a grand party.	_____	_____

Q.3 Tick the correct words in the bracket:

a. The table is (bigger/ smaller) than the stool.
b. Sanjay is (fatter /thinner) than Anil.
c. The football is (smaller / bigger) than the cricket ball.
d. The boy is (heavier / lighter) than the baby.
e. A camel is (taller / shorter) than the horse.

DR. VIRENDRA SWARUP PUBLIC SCHOOL, KALYANPUR
WORKSHEET-2 [2021-22]

Name: _____ **Class II** **Date: _____**
Subject: English

Q.1 Fill in the blanks with my, our, your, his, her, its or their. Use each word only once:

1. We are Indians. We are proud of _____ country.
2. This is _____ seat, please. I sit here every day.
3. Dhriti borrowed some money from me because she had forgotten _____ purse at home.
4. Don't take this car. _____ lights are not working.
5. Gagan brought home some of _____ friends.
6. All the students went to _____ class.
7. Children, open _____ books at Page 17.

Q.2 Convert one to many by adding 's' or 'es' :

1. Wall _____
2. Tomato _____
3. Watch _____
4. Class _____
5. Fox _____
6. Bush _____
7. Monkey _____
8. Kite _____

Q.3 Circle the doing words:

1. The sun rises in the east.
2. Flies spread many diseases.
3. It rains heavily in July and August.
4. A brick layer makes walls.

DR. VIRENDRA SWARUP PUBLIC SCHOOL, KALYANPUR
WORKSHEET-3 [2021-22]

Name: _____ **Class II** **Date: _____**
Subject: English

Q.1 Write the short forms for the followings :

1. Is not _____
2. Are not _____
3. Will not _____
4. Can not _____
5. Can not _____
6. Was not _____
7. Do not _____
8. Does not _____

Q.2

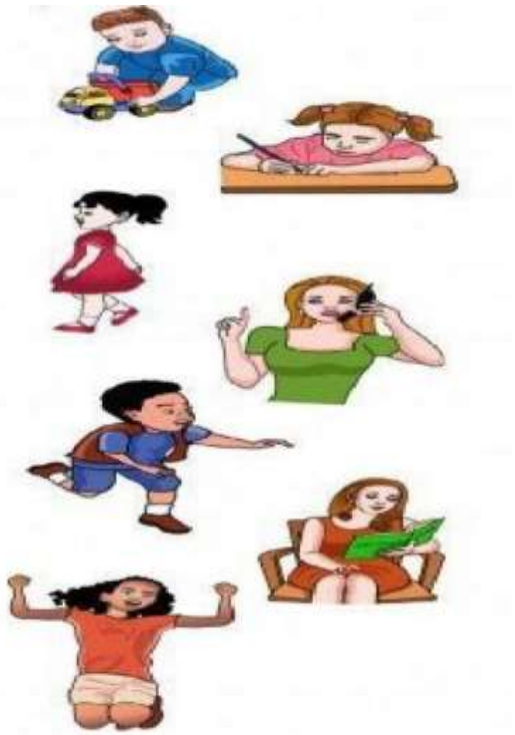

Match the words with their corresponding images:

- walk
- run
- play
- read
- write
- jump
- talk

Read the story below.

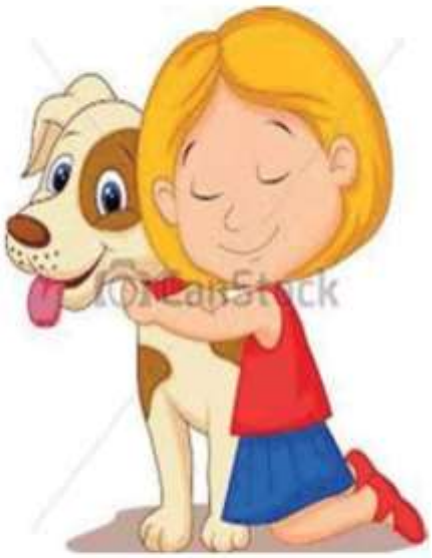

Ida was a kind-hearted girl, and one day when crossing a bridge, she saw two boys on the stream, trying to drown a little dog. So, she ran to the shore, and cried loudly, "Oh! How can you be so cruel to that poor little dog?" The boys looked at her in wonder, and one of them said, "Father told us to drown it." The dog had reached the bank, crept toward Ida. "Poor little fellow," she said, patting his head, "Will you give him to me?" "Yes," said the boys, "You may have him and welcome." Ida thanked the boys and ran home. "Oh! Mamma," she cried, "look at this dear little dog; two boys were trying to drown him and I asked them to give him to me. May I keep him, Mamma?" "My dear child," said Mrs. Mason, "I am very glad to hear that you saved the little dog from pain."

Answer each question.

1. What did Ida see when she was crossing the bridge?

   _____

2. Why did the boys drown the little dog in the stream?

   _____

3. Did the boys give the dog to Ida?

   _____

4. What did Ida's mother say when she heard the story?

   _____

5. How many of you have dogs in your home?

   _____

DR. VIRENDRA SWARUP PUBLIC SCHOOL, KALYANPUR
WORKSHEET-1 [2021-22]

Name: _____ **Class II** **Date: _____**
Subject: EVS

Q.1 Tick the correct option :

a. When is Children's day celebrated?
   i. 14th November ii. 5th September

b. Free meal served on Gurupurab :
   i. Eid ii. Langar

c. Which festival is celebrated by all Indians?
   i. Republic day ii. Gurupurab

d. Sewain is prepared on :
   i. Holi ii. Eid

Q.2 Write T for True and f for False :

a. We can see air. ( )

b. Air gives shapes to things. ( )

c. Air helps to move the things. ( )

d. A very strong wind is called a breeze. ( )

Q.3 Fill in the blanks with the help of clue box :
(clean, feel, seas, Diwali)

a. _____ is the festival of lights.

b. We can _____ air.

c. We should keep our sources of water _____.

d. Large water bodies are called _____.

Q.4 Write the name of the rooms where you find the following items :

(Study room, kitchen, bedroom, Drawing room)

a. 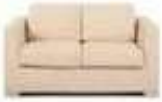

b. 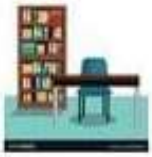

c. 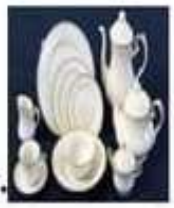

d. 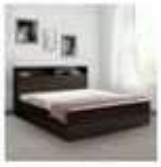

_____ _____ _____ _____

Q.5 Answer the following questions :

i. The three meals of a day are-

a. _____ b._____ c. _____

ii. The house protects us from-

a. _____ b. _____ c. _____

Q.6 Draw one picture of the food that we get from :

a. Plants

b. Animals

DR. VIRENDRA SWARUP PUBLIC SCHOOL, KALYANPUR
WORKSHEET-2 [2021-22]

Name: _____ **Class II** **Date:** _____

Subject: EVS

Q.1 Give two examples of each :-

a. Birds _____ _____

b. Insects _____ _____

Q.2 Fill in the blanks with the help of clue box :-

(tree, climbers, fabric, raincoat)

a. Weak plants that need support are _____.

b. The material of clothes is called _____.

c. _____ is made of plastic and rubber.

d. Monkey lives on _____.

Q.3 Write T for true and F for false statements :-

a. We should wear dirty clothes to look smart. ( )

b. Domestic animals are useful to us. ( )

c. Animals that live on trees are called wild animals. ( )

d. Tree is a tall and strong plant. ( )

Q.4 Write any one difference between :-

Herb	Shrub

Q.5 Answer the following questions in one word :-

a. Write any two types of plants.

Ans. 1. _____ 2. _____

b. How many legs does an insect have ?

Ans. _____

c. Name two types of people who wear uniform.

Ans. 1. _____ 2. _____

d. Name any one type of cloth.

Ans. _____

Q.6 Label the parts of plant using the clue box :-

(stem, fruit, flower, root, leaf)

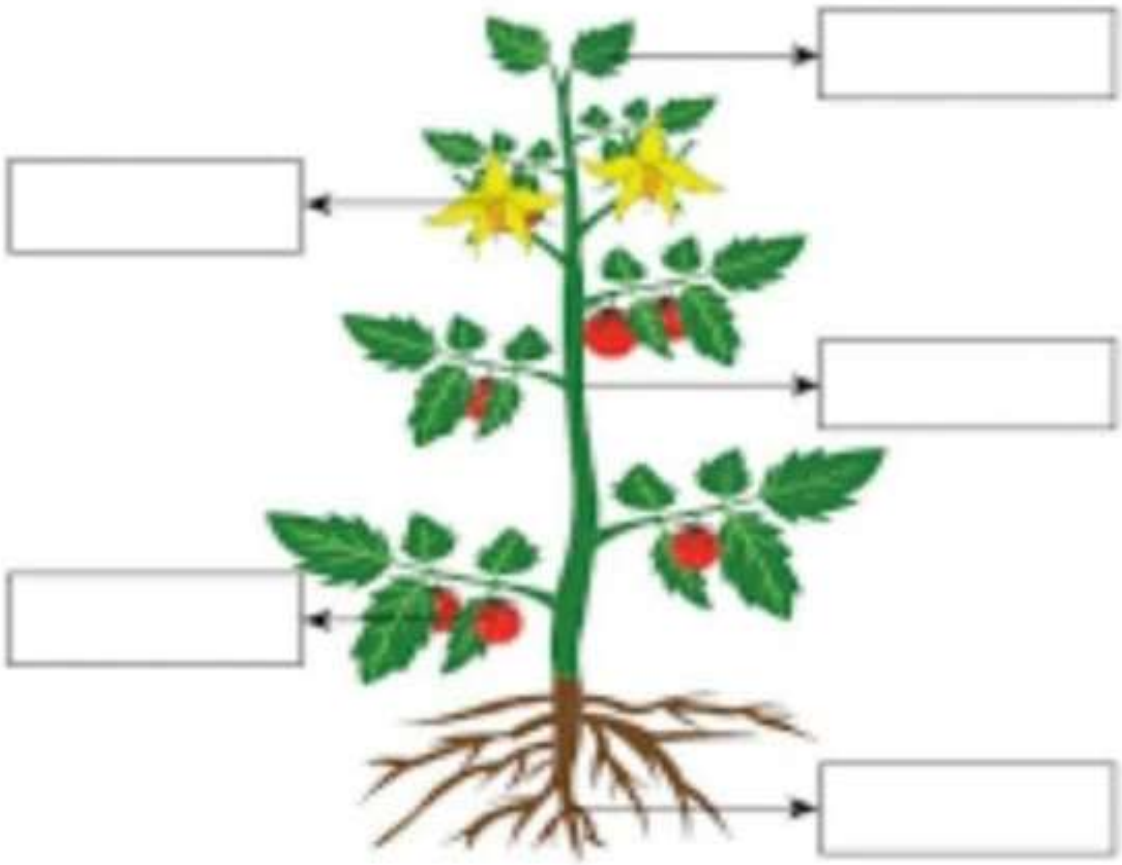

Name these:

(a) Two vegetables which can be eaten raw.

.....

(b) Name any two dry fruits.

.....

(c) Two fruits that are used to make juice.

.....

(d) Two vegetables that are green in colour.

.....

(e) Name any two fruits that have many seeds.

.....

(f) Name any two useful things that we get from plants.

.....

(g) Name any two cereals that you eat.

.....

(h) Name any two food items that are your favourite.

.....

DR. VIRENDRA SWARUP PUBLIC SCHOOL, KALYANPUR
WORKSHEET-1 [2021-22]

Name: _____ **Class II** **Date: _____**
Subject: MATHS

Write the correct time under each clock.

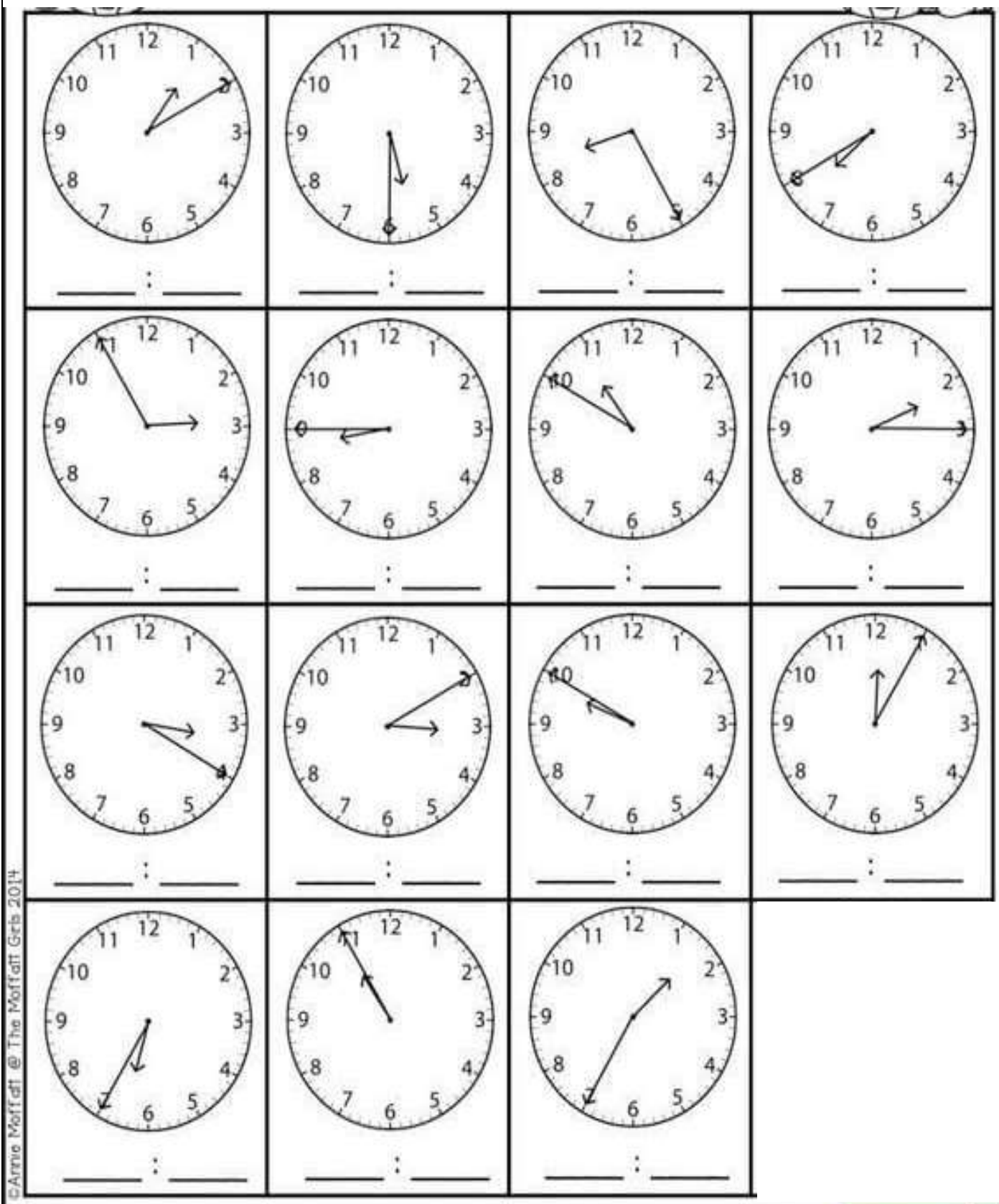

DR. VIRENDRA SWARUP PUBLIC SCHOOL, KALYANPUR

WORKSHEET-2 [2021-22]

_____ **Class II** **Date: _____**

Subject: MATHS

Do as directed.

Mehtal Math

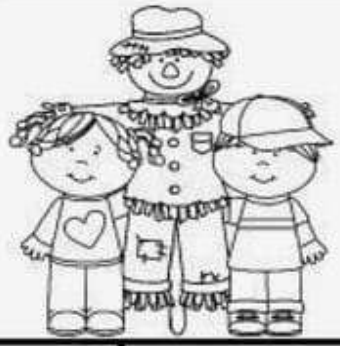

Number	10 More	10 Less	100 More	100 Less
348				
652				
749				
861				
537				
289				
445				

DR. VIRENDRA SWARUP PUBLIC SCHOOL, KALYANPUR
WORKSHEET-3 [2021-22]

Name: _____ **Class II** **Date: _____**
Subject: MATHS

Answer the questions according to the calendar.

March

Sun	Mon	Tue	Wed	Thu	Sat	
1	2	3	4	5	6	7
8	9	10	11	12	13	14
15	16	17	18	19	20	21
22	23	24	25	26	27	28
29	30	31				

1. The electricity bill of Aarya is due on the first Friday of March. What is the due date of the bill? _____

2. Aarya forgot to pay the bill on time. She paid the bill when it was three days overdue. When did she pay the bill? _____

3. What is the date on the last Monday of March in the given year? _____

4. Which day of the week is March 29? _____

5. Which day of the week is March 14? _____

6. How many Wednesdays are there in March? _____

7. How many days are there in March? _____

8. There are always five Sundays in the month of March. True or False?

DR. VIRENDRA SWARUP PUBLIC SCHOOL, KALYANPUR
WORKSHEET-4 [2021-22]

Name: _____ **Class II** **Date: _____**
Subject: MATHS

Solve the given sums and colour the picture acccording to the colour code.

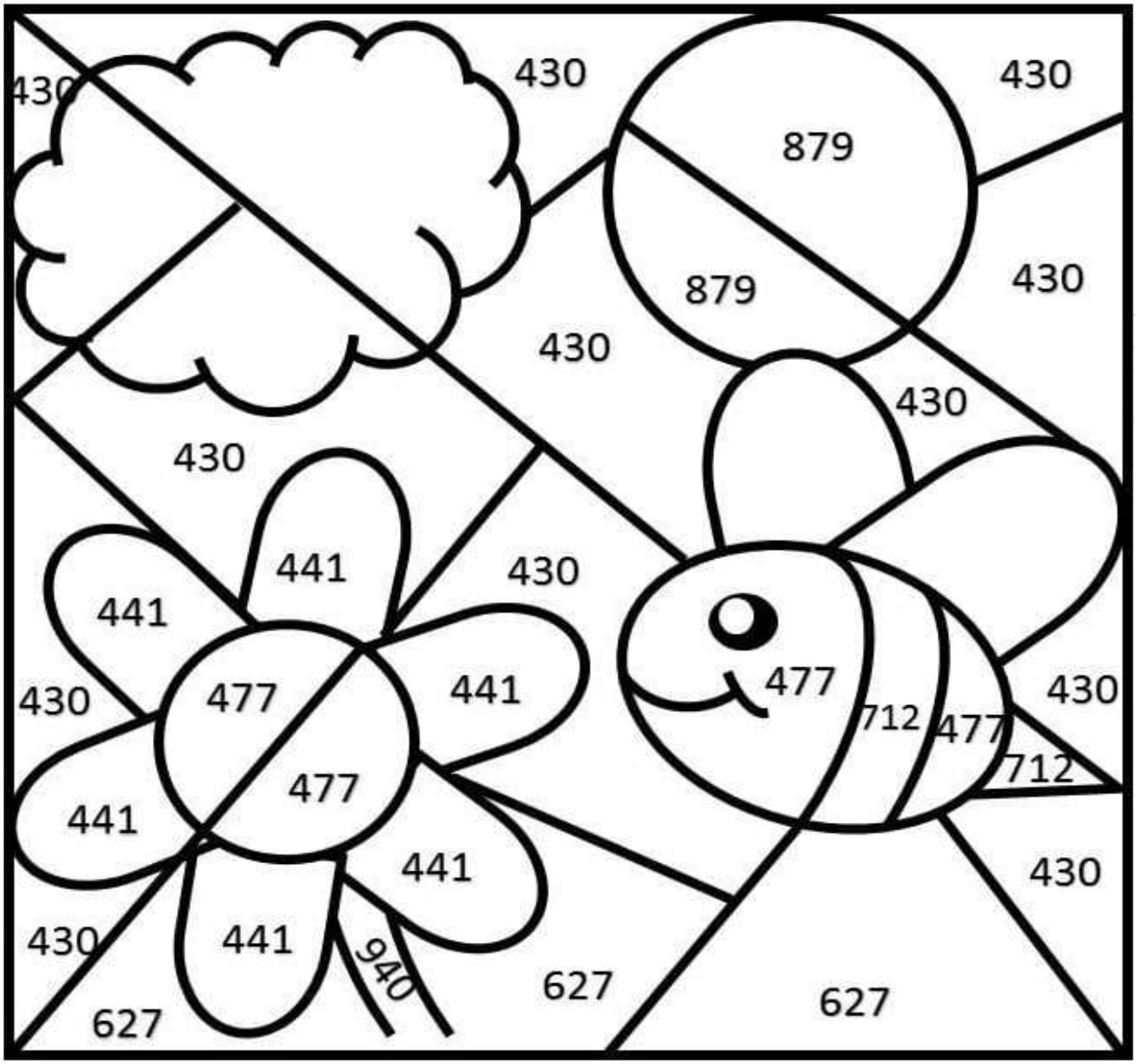

Blue	Orange	Yellow	Black	Green	Red	Brown
269 + 161 =	178 + 299 =	192 + 687 =	477 + 235 =	873 + 67 =	179 + 262 =	460 + 167 =

DR. VIRENDRA SWARUP PUBLIC SCHOOL, KALYANPUR
WORKSHEET-5 [2021-22]

Name: _____ **Class II** **Date: _____**
Subject: MATHS

Solve the given puzzle

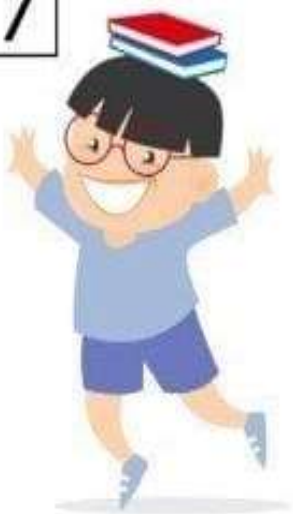

						6	+		=	7				
						+		+						
			+		=	2		2	+		=	6		
		+				=		=						
		4							+	3	=			
		=										+		
			+		=	7						2		
				+								=		
				7							+		=	9
				=							+			
5	+		=								5			
		+									=			
		1		3				2	+		=			
		=		+				+						
			+		=	7								
				=				=						
					+		=	8						

DR. VIRENDRA SWARUP PUBLIC SCHOOL, KALYANPUR
WORKSHEET-1 [2021-22]

Name: _____ **Class II** **Date: _____**
Subject: HINDI

प्रश्न 1 चित्र देखकर सही जोड़े बनाइए –

(क) 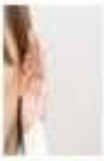 बोलना ( )

(ख) 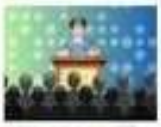 लिखना ( )

(ग) 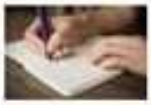 पढ़ना ( )

(घ) 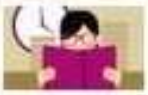 सुनना ( )

प्रश्न 2 कोई एक नाम लिखिए –

1. जगह का नाम _____
2. जानवर का नाम _____
3. व्यक्ति का नाम _____
4. वस्तु का नाम _____

प्रश्न 3 खाली स्थान भरिए –

कुतर	खुल	चुहिया	पुड़िया

1. एक _____थी ।
2. बुढ़िया _____ बना रही थी ।
3. चुहिया _____ रही थी ।
4. पुड़िया _____ गई ।

प्रश्न 4

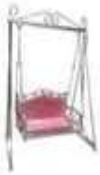

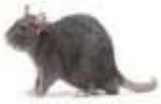

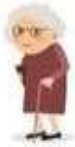

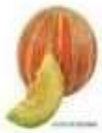

चित्र देखकर शब्द लिखिए –

_____ _____ _____ _____

प्रश्न 5 शब्द पढ़कर चित्र बनाइए –

सूरज

मुरली

प्रश्न 6 दिए गए प्रश्नों के सही उत्तर पर गोला बनाइए –

1. चुहिया का क्या नाम था ? चुटकी/मुटकी
2. चुहिया क्या उठाकर भागी ? चुहिया/पुड़िया
3. रूपा बाज़ार से क्या लाती है? आलू/झाड़ू
4. रूपा कैसी लड़की है? सीधी–सादी/चालाक
5. हम पुस्तक में लिखी बात कैसे समझते हैं? लिखकर/पढ़कर

प्रश्न 7 जोड़कर शब्द बनाइए –

आ

लू

भा

_____

_____

DR. VIRENDRA SWARUP PUBLIC SCHOOL, KALYANPUR
WORKSHEET-2 [2021-22]

Name: _____ **Class II** **Date: _____**
Subject: HINDI

प्रश्न १ दिए गए गद्यांश को पढ़कर प्रश्नों के उत्तर दीजिए :

एक घने जंगल मे एक शक्तिशाली हाथी रहता था। वह बहुत जिद्दी था।जंगल के सभी जानवर हाथी से डरते थे। गीदड़ तो उससे बहुत परेशान थे, क्योंकि उनके बच्चे हाथी के पांव के नीचे कुचले जाते थे। वे हमेशा यही सोचते थे कि किसी तरह यह हाथी मर जाए तो उनके बच्चों के जीवन की रक्षा हो सके।

(क) एक घने जंगल मे कौन रहता था?
उत्तर: ----------

(ख) हाथी से कौन डरता था?
उत्तर: ----------

(ग) गीदड़ के बच्चे किसके पांव के नीचे कुचले जाते थे?
उत्तर: ----------

प्रश्न २ नाम की जगह लिखे गए शब्दों को लिखिए:

(क) मुझे मोर बहुत पसंद है। ----------

(ख) वह फल मीठा है। ----------

(ग) हम सब भारतीय हैं। ----------

(घ) मेरे पास कुछ रुपए हैं। ----------

(ङ) अपना काम पूरा करो। ----------

DR. VIRENDRA SWARUP PUBLIC SCHOOL, KALYANPUR

WORKSHEET-1 [2021-22]

_____ **Class II** **Date: _____**

Subject: G.K.

Spot 10 differences between the pictures and colour them.

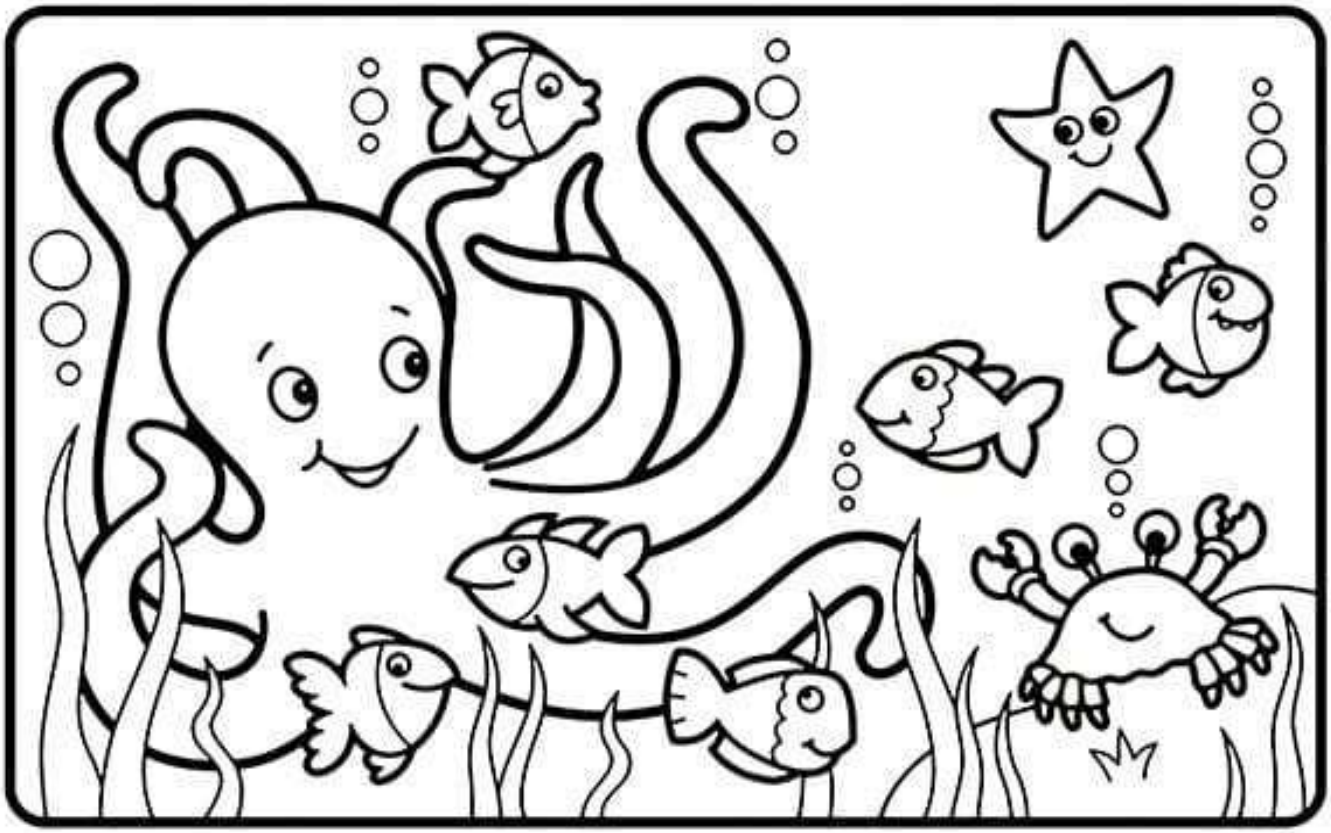

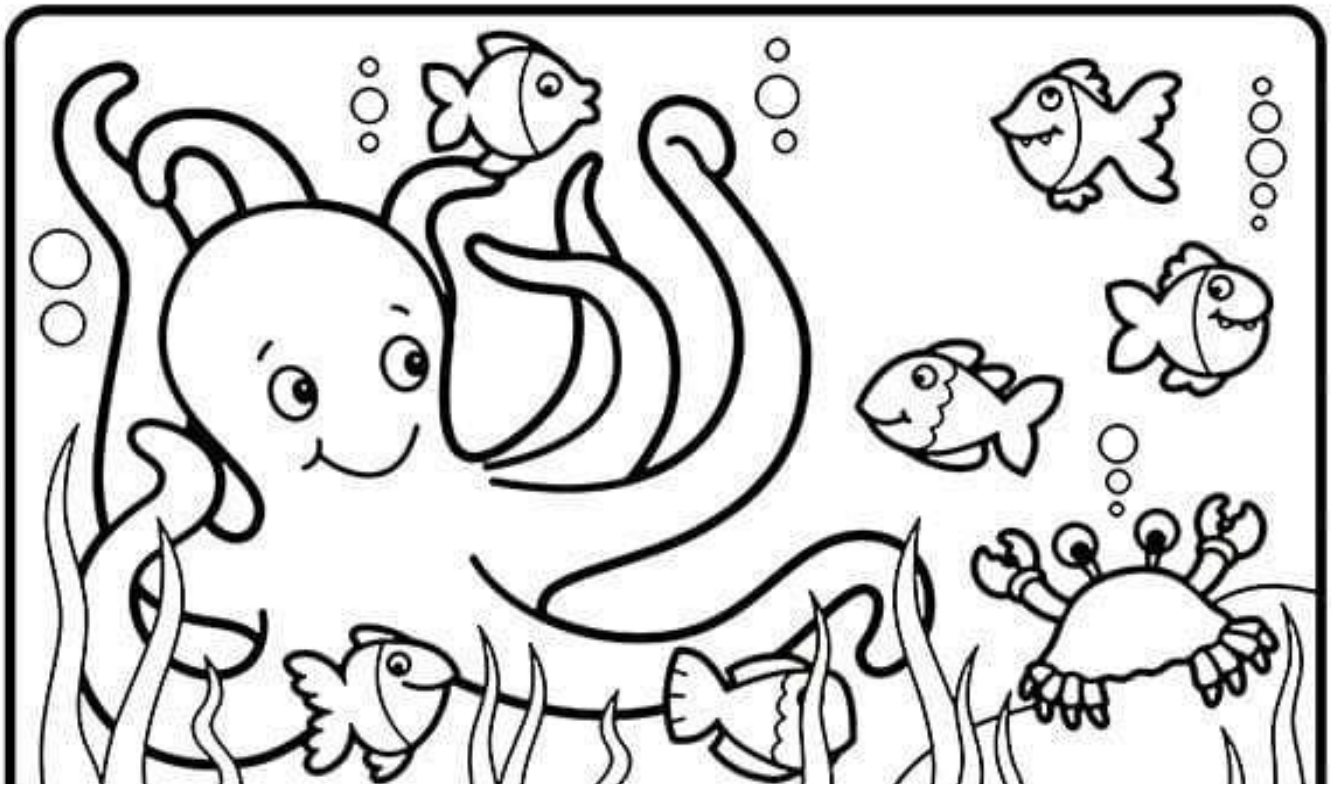

DR. VIRENDRA SWARUP PUBLIC SCHOOL, KALYANPUR
WORKSHEET-2 [2021-22]

Name: _____ **Class II** **Date: _____**
Subject: G.K.

Answer the following in one word:

1. Which bird is the symbol of peace? _____
2. How many bones are there in our body? _____
3. Who discovered Penicillin? _____
4. Who was popular as "**Neta Ji"**? _____
5. Which is the master control of our body? _____
6. What is the capital of Uttarakhand? _____
7. Gandhinagar is the capital of which state? _____
8. What is the colour of Giraffe's tongue? _____
9. Who is the current President of India? _____
10. Which state is also known as the **"Fruit Bowl"** of India? _____

Who am I ?

1. Slow and steady is my pace.

   I always win when there is race. _____

2. Quack, quack, quack is my sound.

   In water or on land I am found. _____

3. I am yellow. You take off my peel

   before you eat me. _____

4. I can treat you when you have a toothache. _____

5. I can cook nice dishes in a restaurant. _____

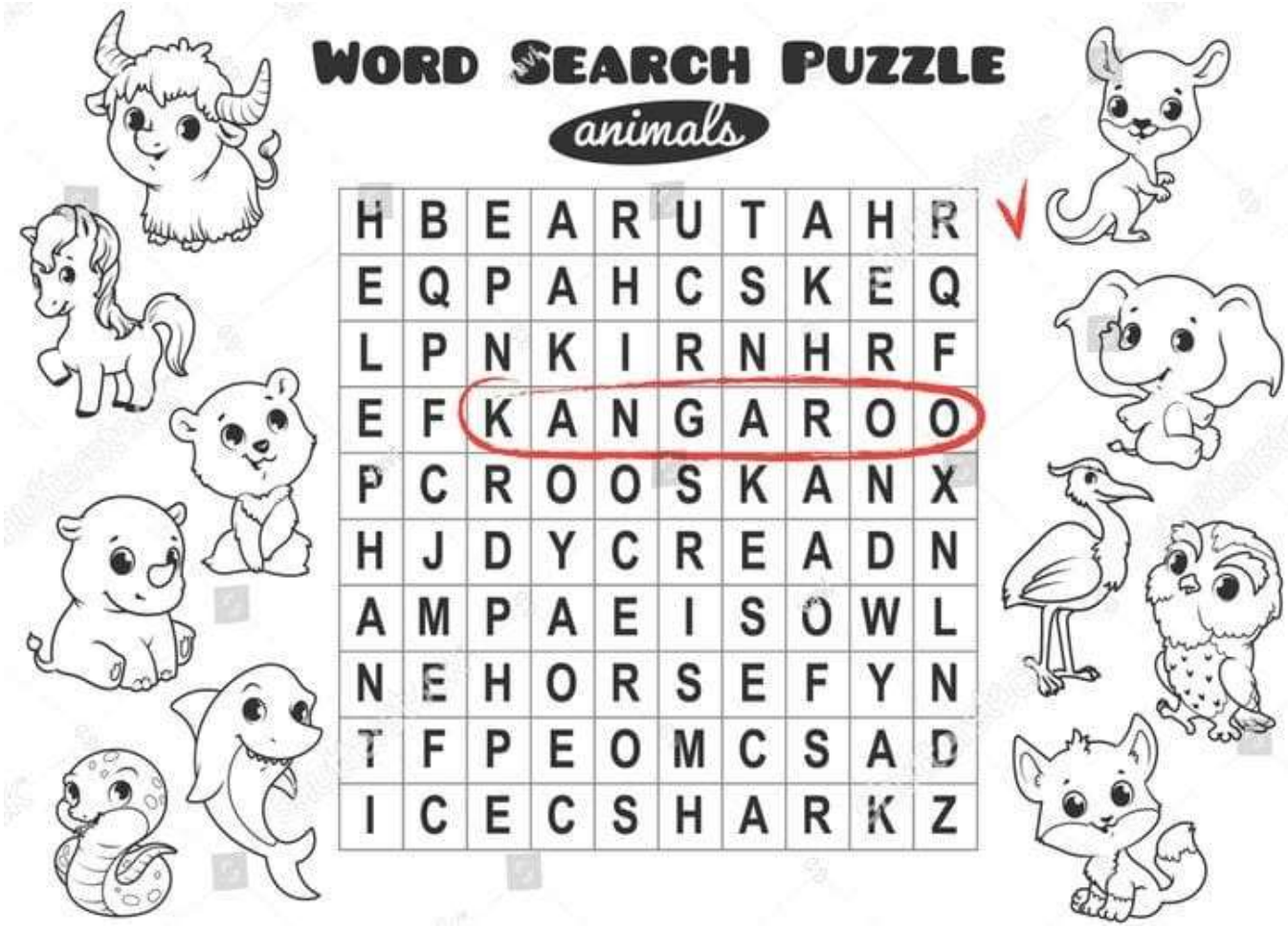

Search the animals name from the given puzzle

Read and improve your knowledge:

1. A crocodile cannot stick its tongue out.
2. A shrimp's heart is in its head.
3. It is physically impossible for pigs to look up into the sky.
4. Like fingerprint everyone's tongue print is different.
5. A shark is the only known fish that can blink with both eyes.
6. An ostrich's eye is bigger than its brain.
7. Tigers have stripped skin, not just stripped fur.
8. A cat has 32 muscles in each ear.

DR. VIRENDRA SWARUP PUBLIC SCHOOL, KALYANPUR
WORKSHEET-1 [2021-22]

Name: _____ **Class II** **Date: _____**
Subject: Computer

1. Choose the correct answer

a. A _____ is used to point and select any object on the computer.

i) Keyboard ii) Mouse iii) Monitor iv) Joystick

b. The parts of a computer which you can touch and see are called

i) Mouse ii) Hardware iii) Input iv) Software

c. The most common input device in a computer is

i) Printer ii) Monitor iii) CPU iii) Keyboard

d. _____ displays all the work that we do on a computer.

i) Keyboard ii) TV iii) Monitor iv) Output

e. _____ is a popular output device which helps to play the recorded sound and music.

i) Microphone ii) Input ii) Printer iv) Output

2. Write A for advantage and D for disadvantage in the given circle after identifying the statement.

a. A computer can work faster than a human being. ◯
b. Working for long hours can cause health problems. ◯
c. A computer data can be lost due to virus attack. ◯
d. A computer never makes mistakes. ◯
e. Computer can remember a lot of things. ◯

3.Answer in one word.

a. The device used to enter information.
b. The part of a computer which does processing.
c. Result is also known as
d. One output device which shows us the result.
e. Name one electronic device

4. Write any two things you can do by using a computer.

1 _____

2 _____

5.

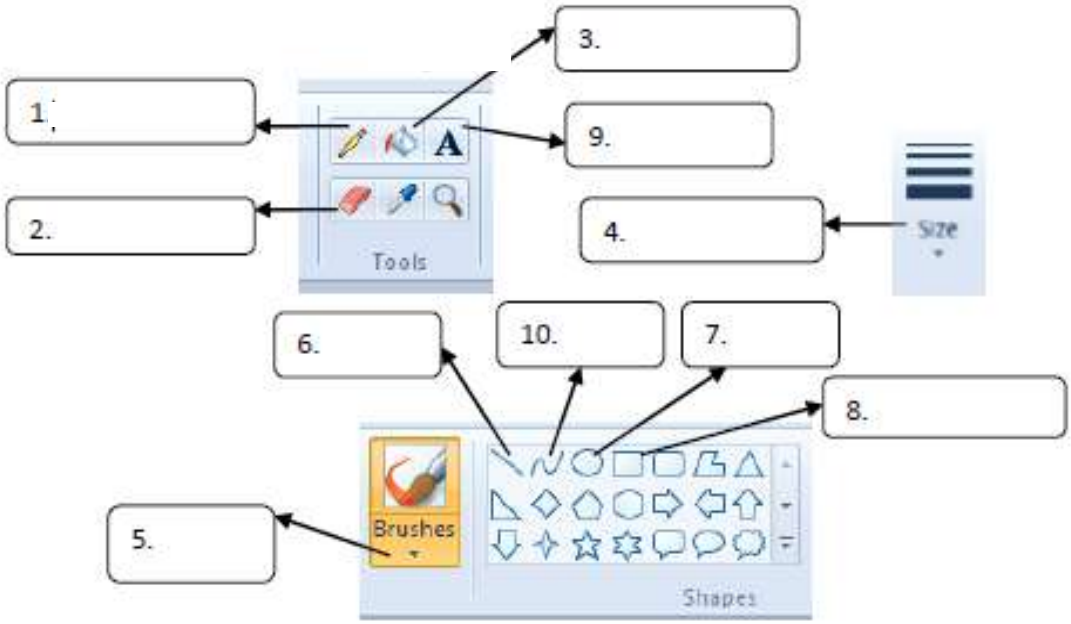

Identify the given below different tools used in MS Paint :

6. Answer the following questions:

1) Write any two places where computers are used.

Ans: i) _____

ii) _____

2) What is the full form of CPU ?

Ans:_____

___

3) Name the computer on which we can write using special purpose pen.

Ans: -

_____

4) Which machine is used to withdraw money?

Ans:

_____